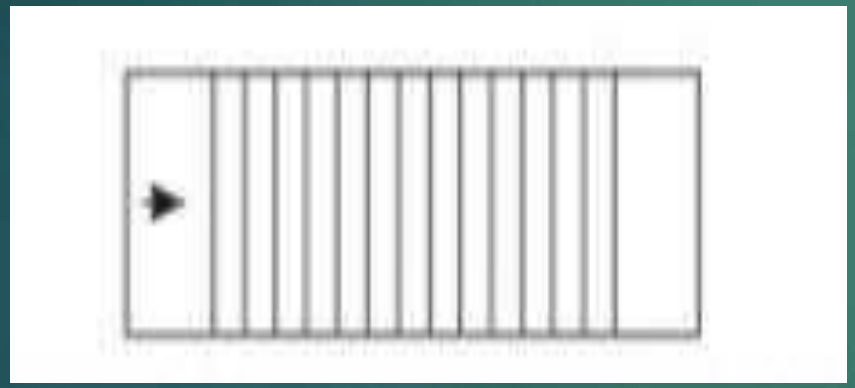

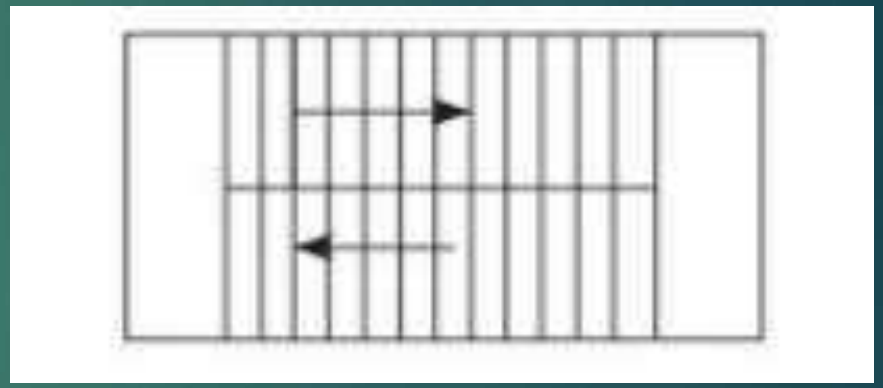

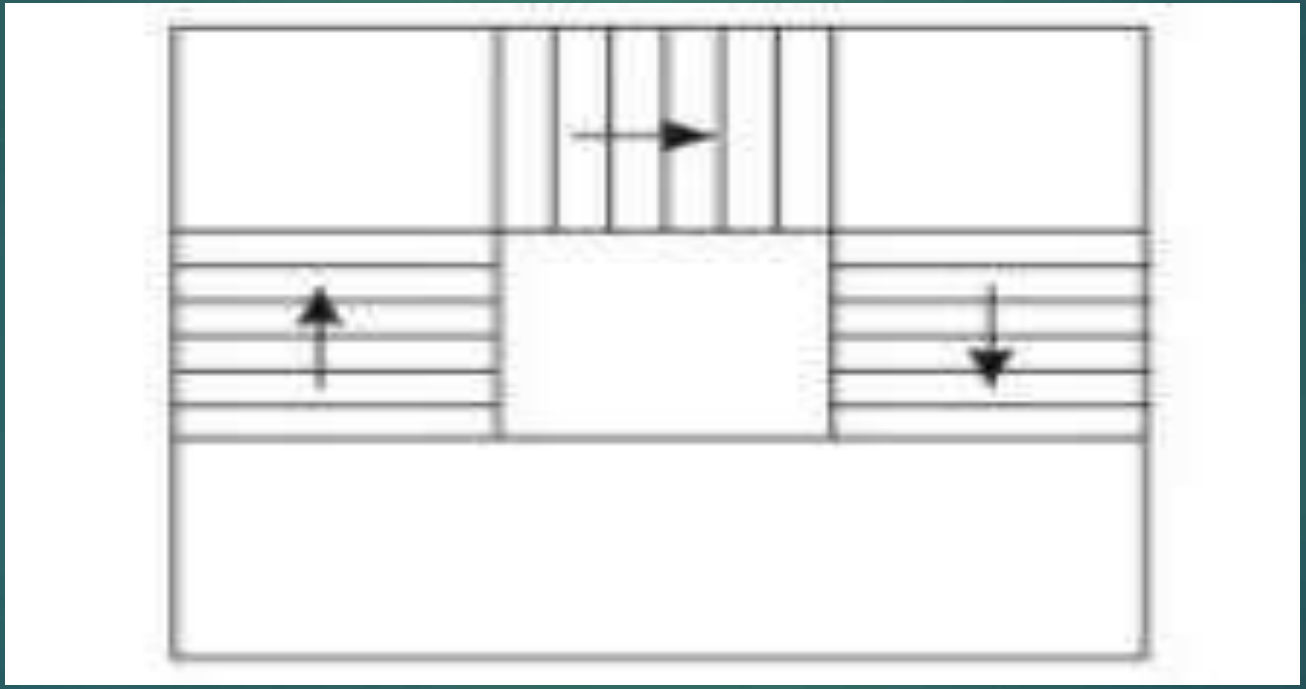

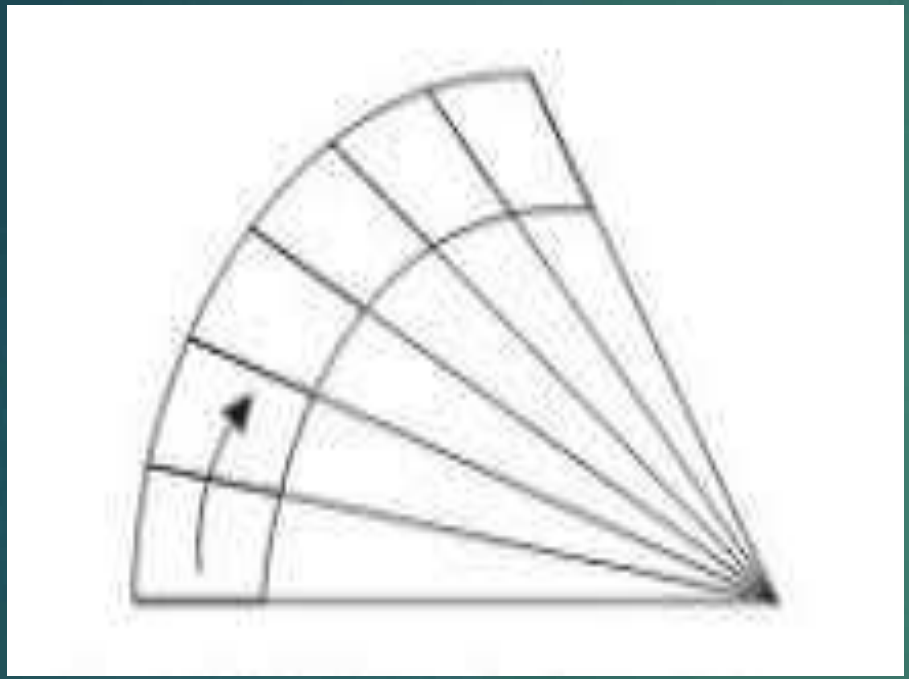

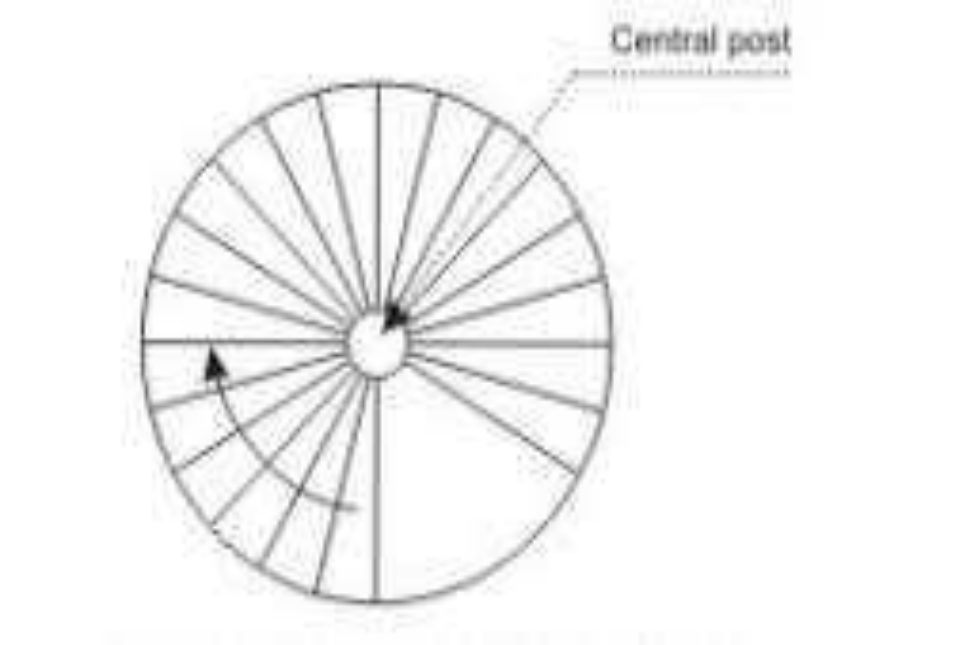
Central post

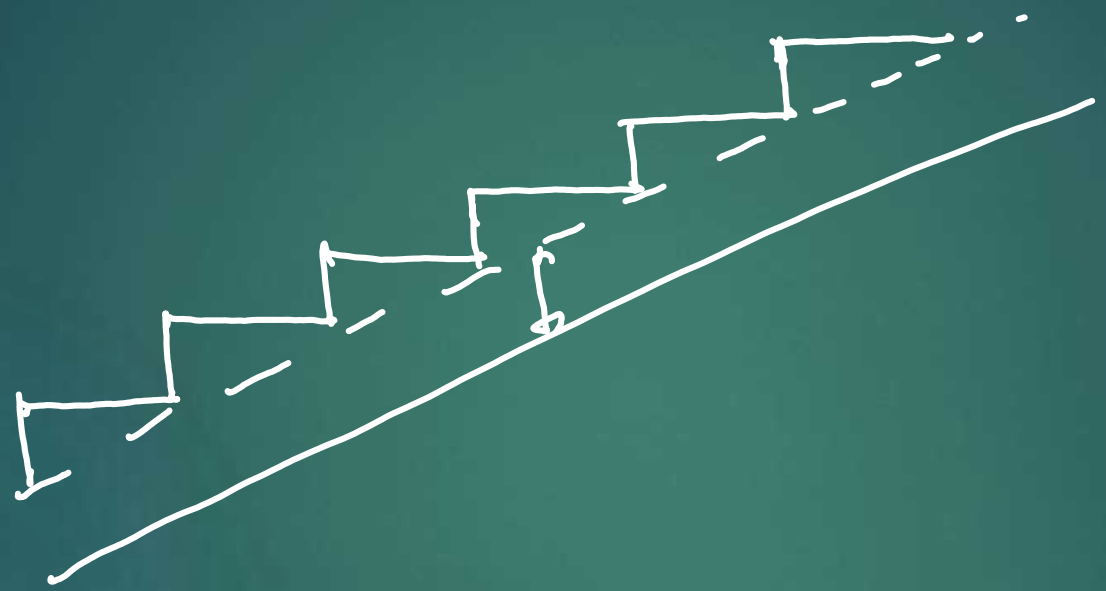

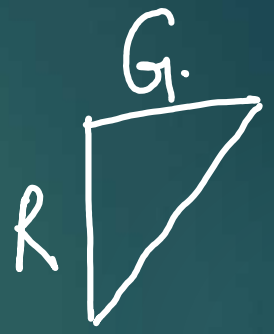
G.
R

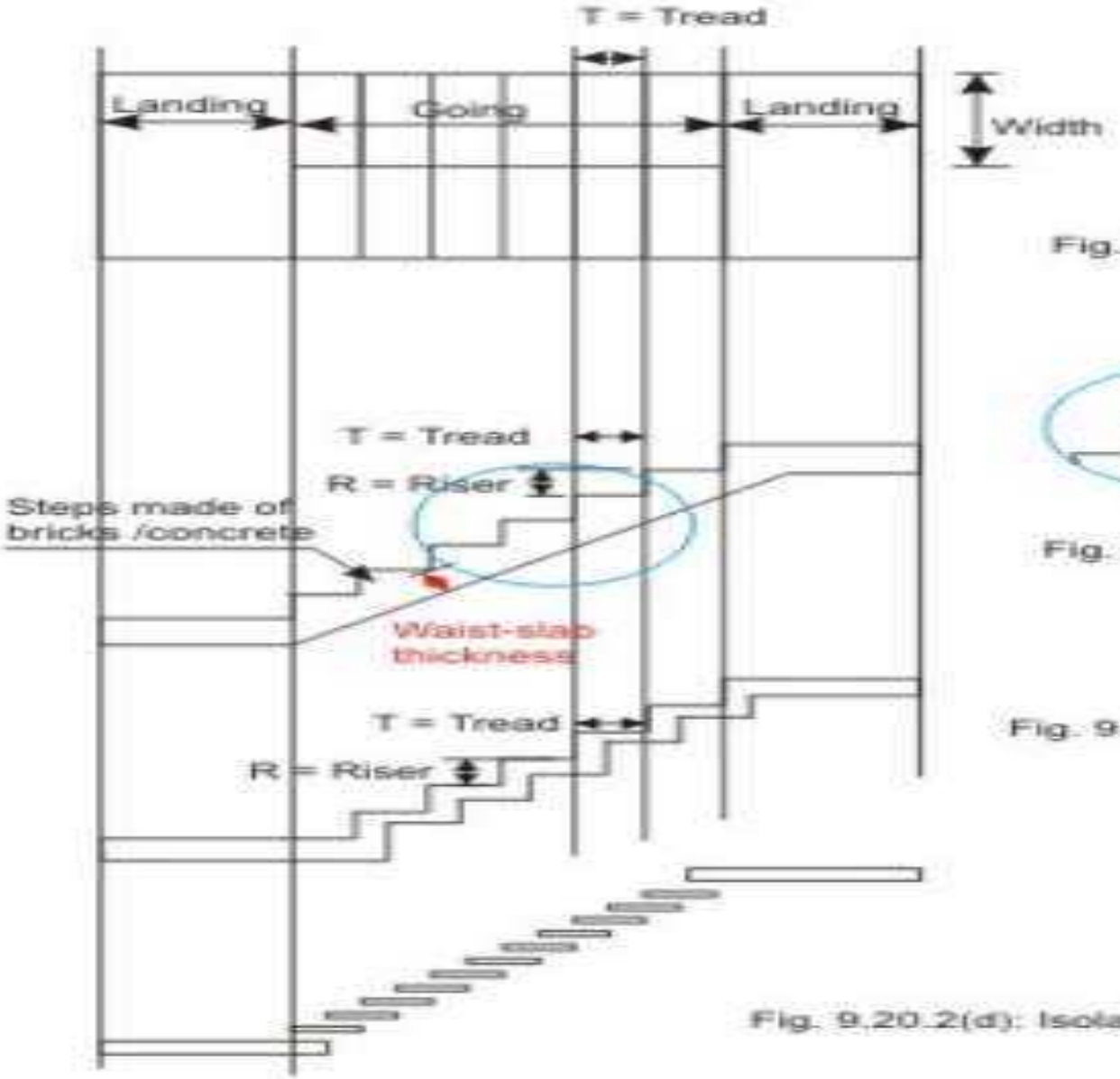

Fig. 9.20.2(a): Plan

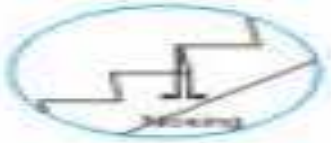

Fig. 9.20.2(b): Waist-slab type

Fig. 9.20.2(c) Tread-riser type

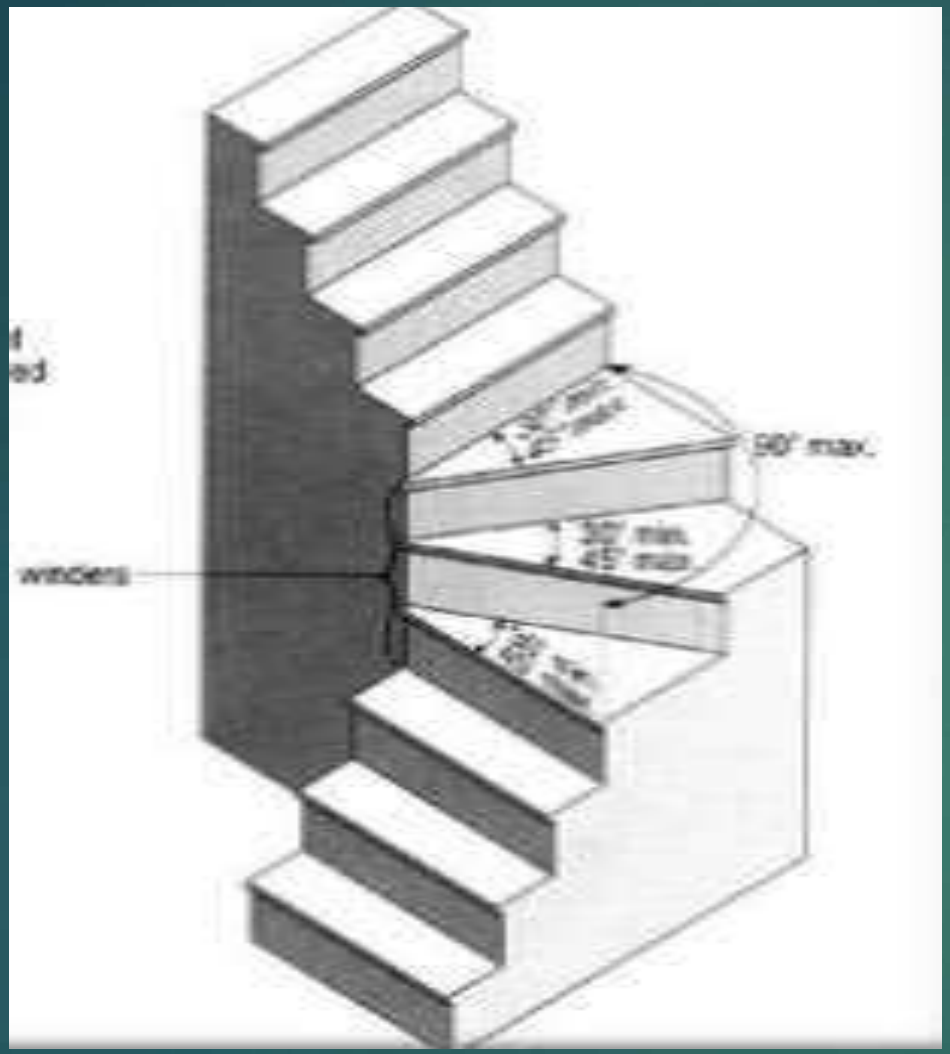

Fig. 9.20.2(d): Isolated tread slab

winders
40° max.
30° min.
45° max.

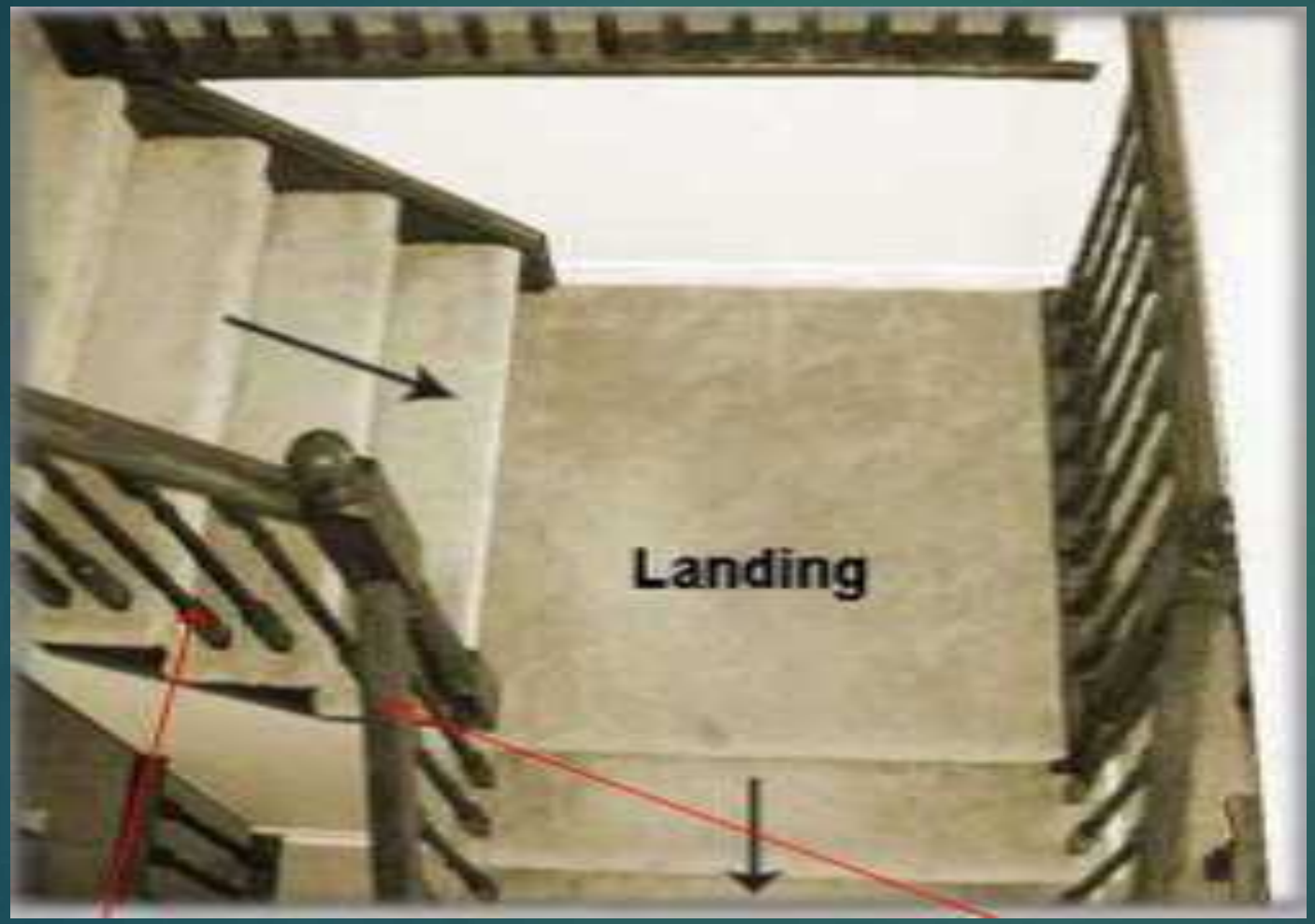
Landing

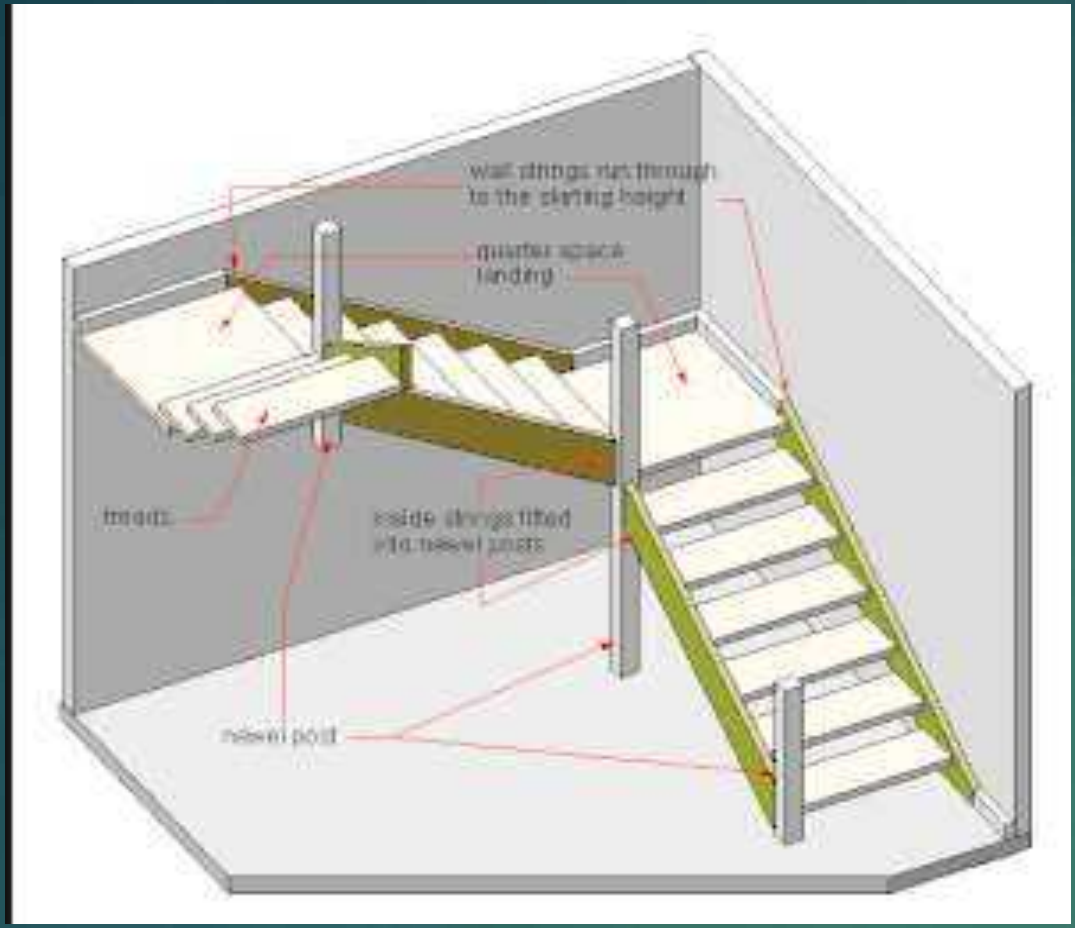
wall strings run through
to the starting height
quarter space
landing
treads
inside strings fitted
into newel posts
newel post

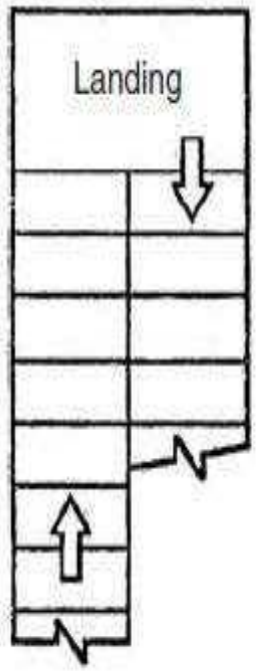

Fig. 8.36. Dog legged stair

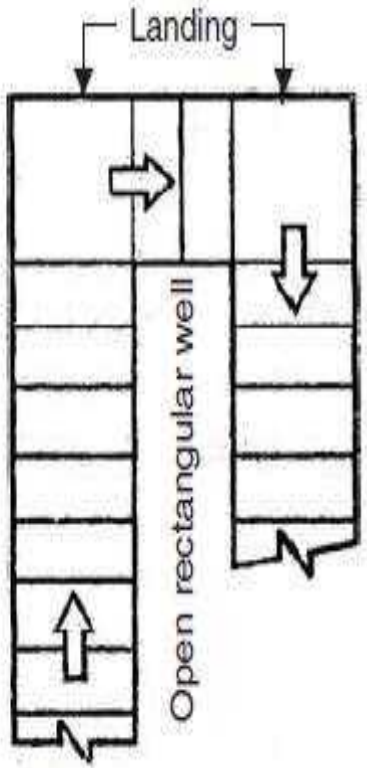

Fig. 8.37. Open well (newel) stair

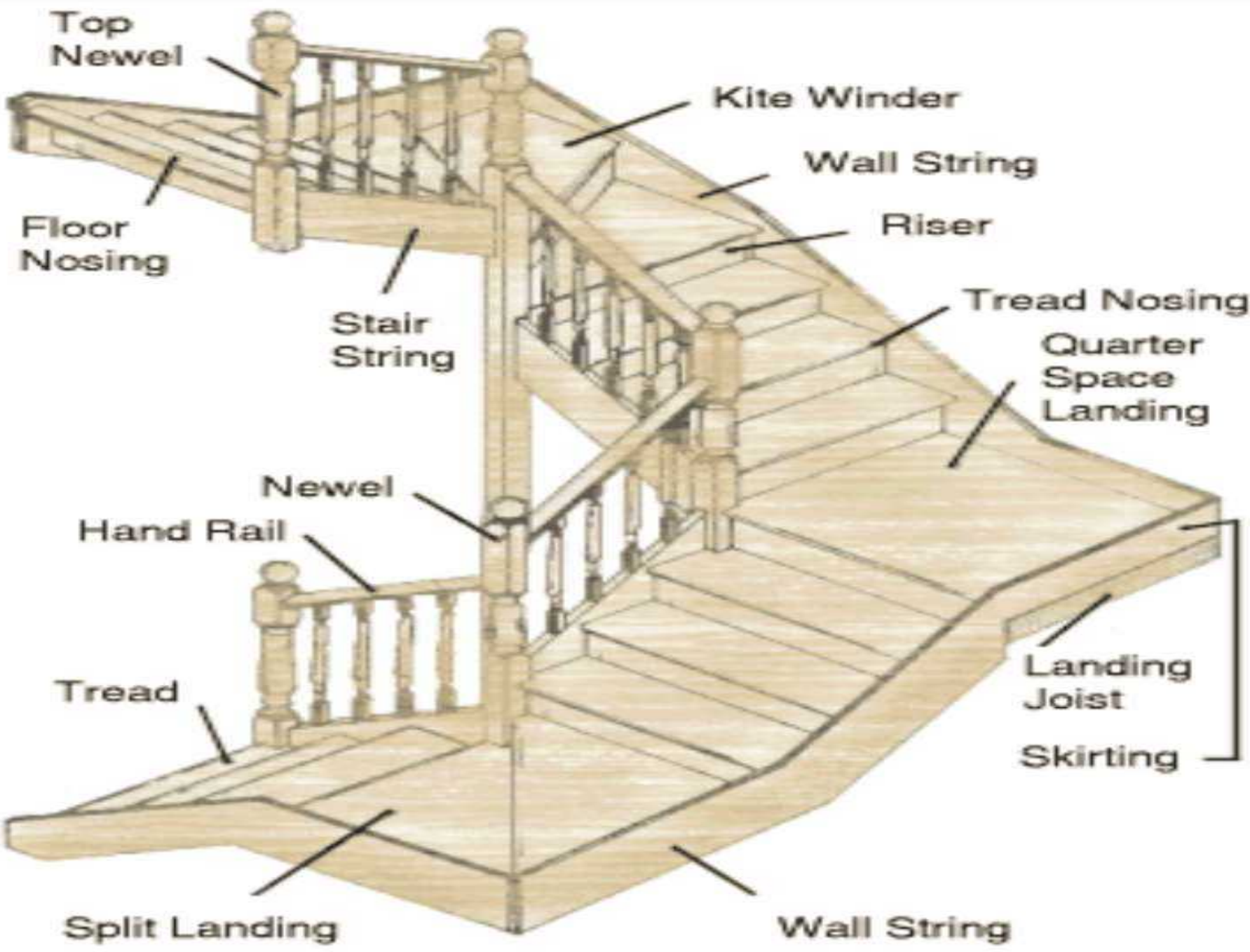

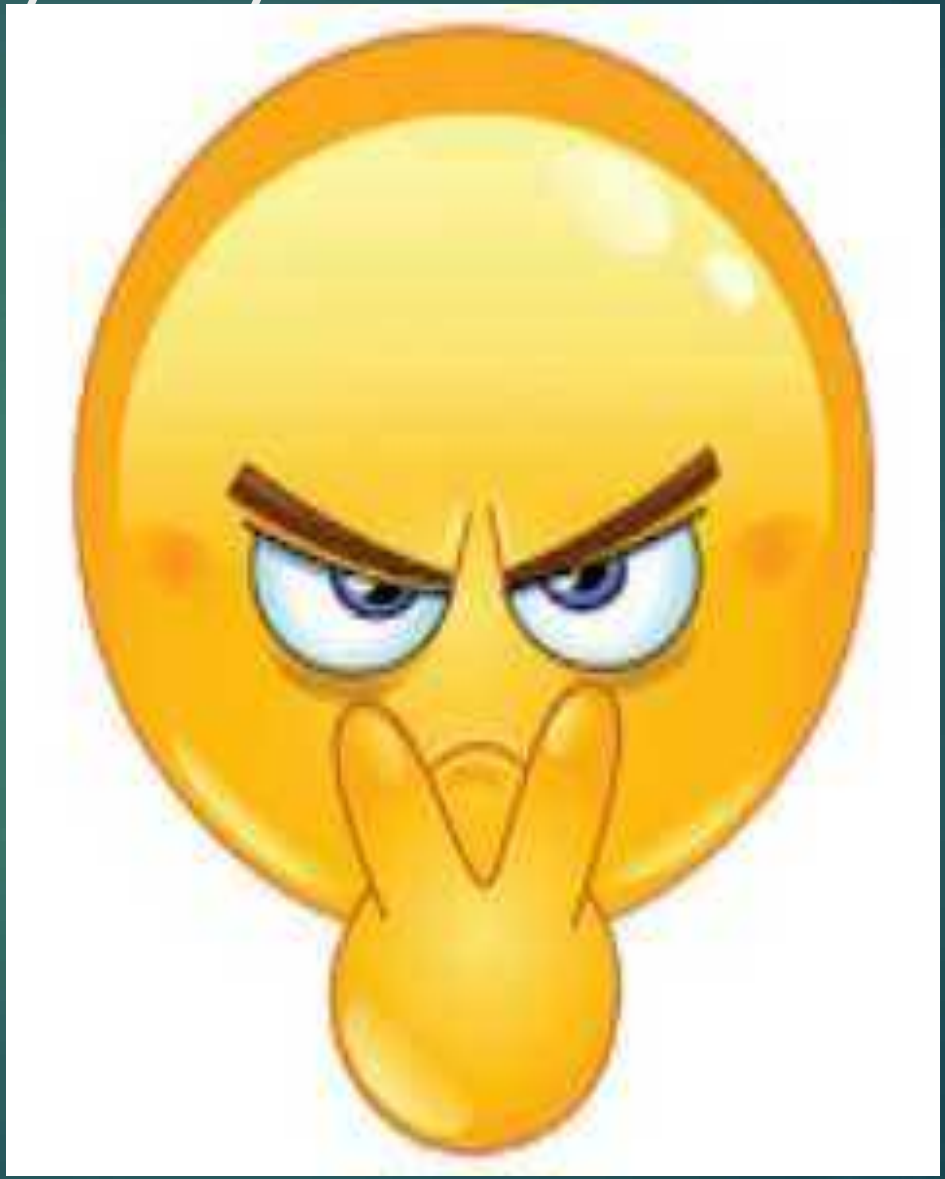

Top
Newel
Kite Winder
Wall String
Riser
Floor
Nosing
Stair
String
Tread Nosing
Quarter
Space
Landing
Newel
Hand Rail
Landing
Joist
Tread
Skirting
Split Landing
Wall String

Samajh mein aaya kya

Q.1 Verticale posts that holds up the Handrails?

(a.) Baluster

(b.) Newel

(c.) Winders

(d.) Risers.

Q.(2) Verticale Headroom above any steps is generally.

(a.) 2m

(b.) 3m

(c.) 4m

(d.) None of the above.

Q.(5) The Sum of 2R+G generally not less than(mm)

(a.) 550

(b.) 770

(c.) 250

(d.) 300

Q.(9) Horizontal projection b/w the first and last wise of Inclined flight. ?

(a.) Nosing

(b.) Waist

(c.) Going

(d.) Landing.

Q.5 Most Comfortable Stairs is.

(a.) open Newel

(b.) dog legged.

(c.) Spiral

(d.) Helicoidal stairs.

Q.6 Most Common angle of pitch in stairs is. ?

(a) 25°

(b) 38°

(c) 45°

(d) 90°

Q.7 _____ is used to change the direction of stairs without landing. ?

(a.) Wall string
(b.) Winders
(c.) skirting
(d.) Newel.

Q.8 Dimension range of Tread & rise for Public Building stairs is?

(a) 300mm & 150mm

(b) 150mm & 300mm

(c) 300mm & 300mm

(d) 270mm & 190mm.

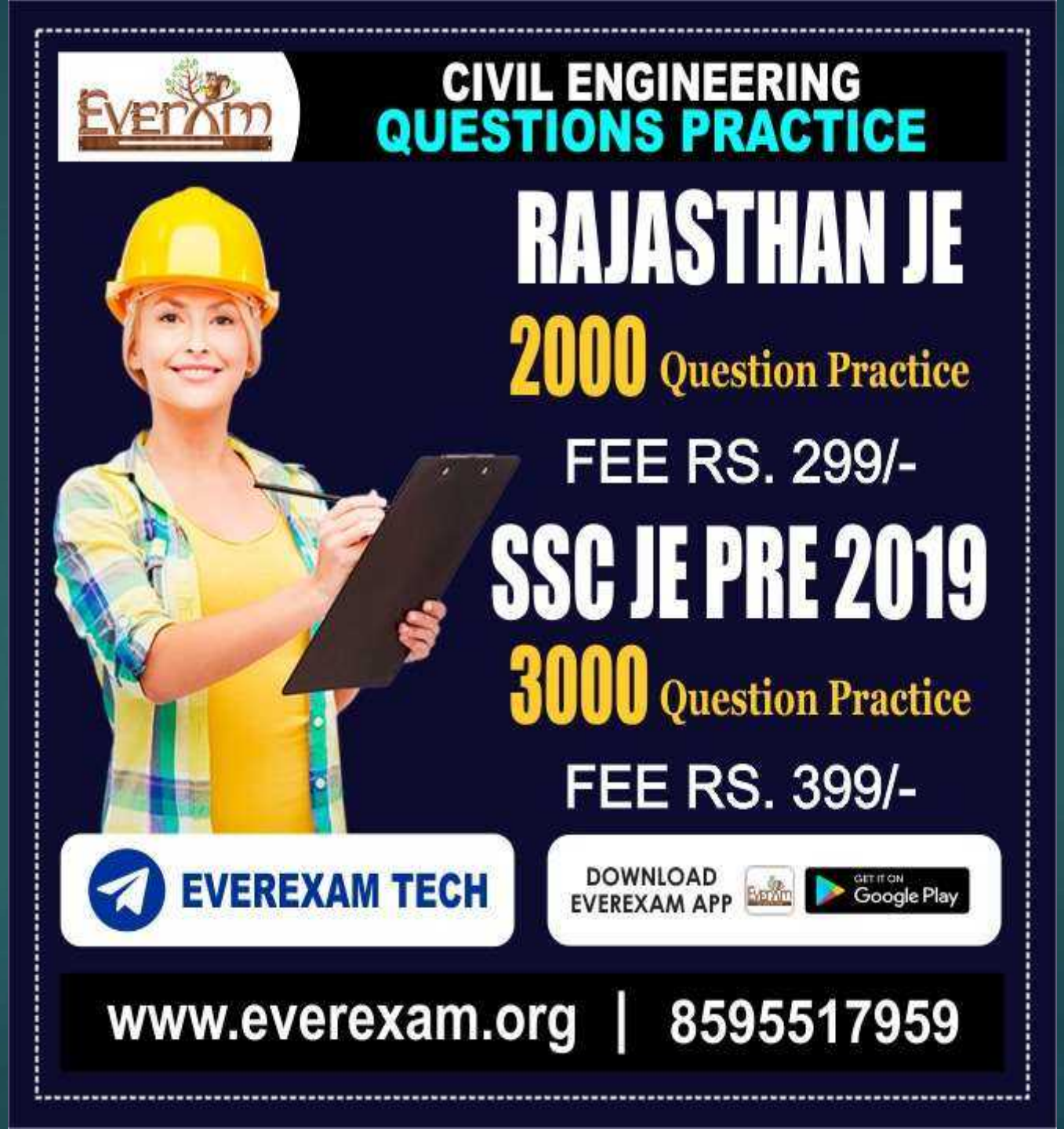
EverXm
CIVIL ENGINEERING
QUESTIONS PRACTICE
RAJASTHAN JE
2000 Question Practice
FEE RS. 299/-
SSC JE PRE 2019
3000 Question Practice
FEE RS. 399/-
EVEREXAM TECH
DOWNLOAD
EVEREXAM APP
GET IT ON
Google Play
www.everexam.org | 8595517959